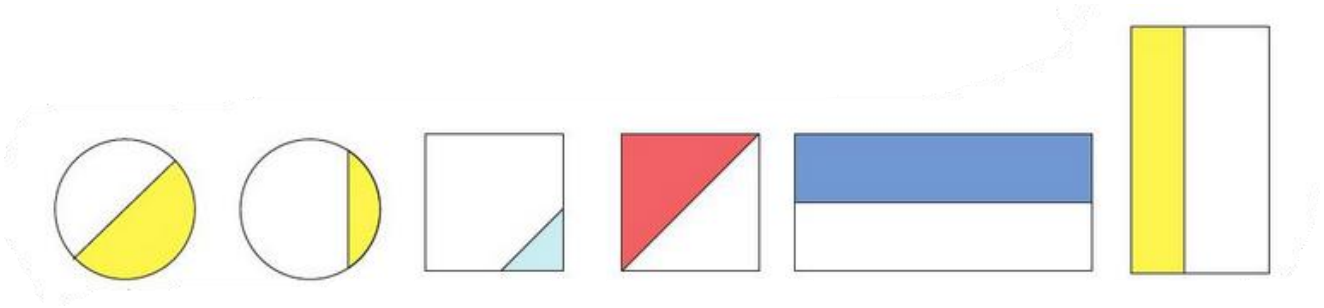

In some of the figures the colored part is exactly **half** of them. Which are they?

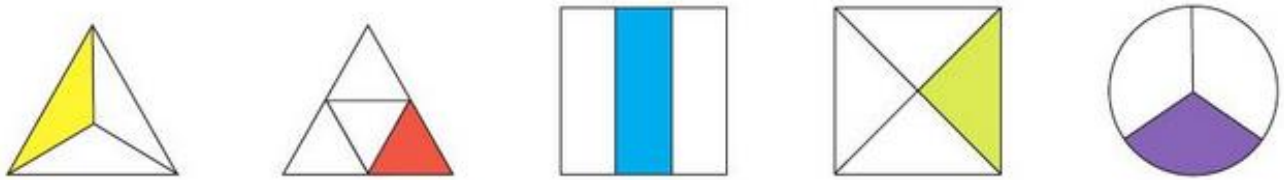

In some of the figures, the colored part is exactly **a third** of them. Which are they?

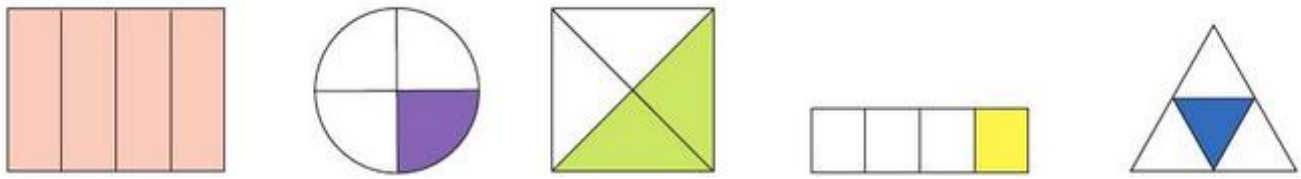

In some of the figures, the colored part is exactly **quarter** of them. Which are they?

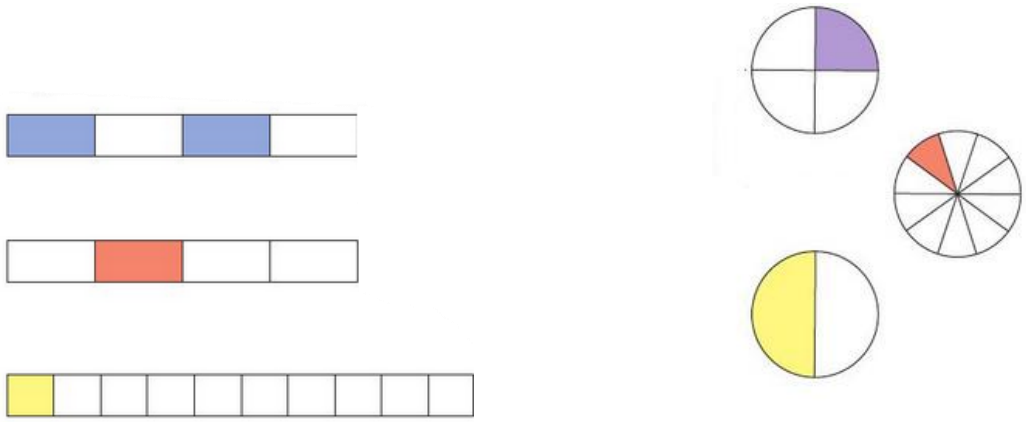

In some of the figures, the colored part is exactly **a tenth** of them. Which are they?